Circle 10 apples. Circle 10 oranges. Write how many are in each group.

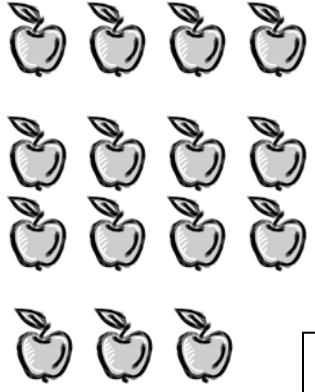

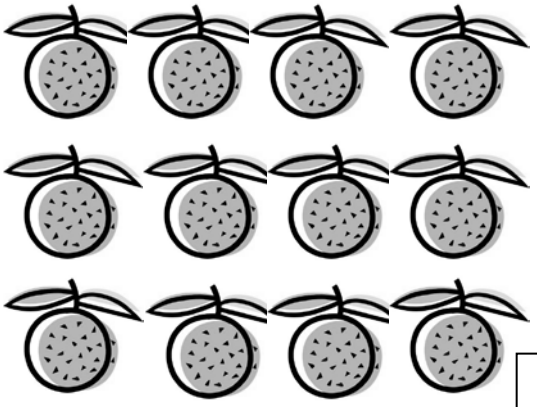

✓ Check the group that has *less*.

Circle 10 spoons. Circle 10 forks. Write how many are in each group.

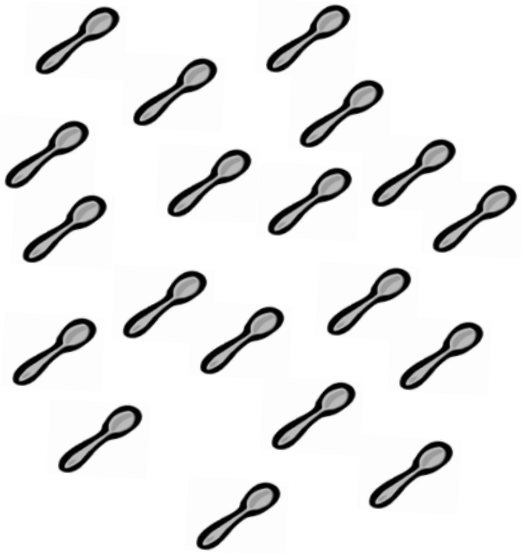

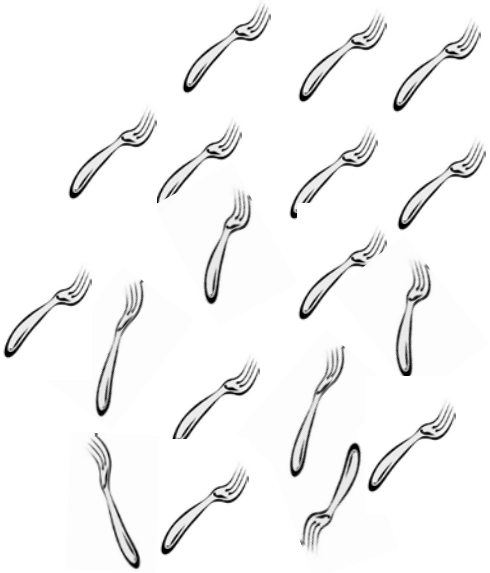

Circle *more* or *less*.

_____ is _____ than _____

more

less

This work is licensed under a Creative Commons Attribution-NonCommercial-ShareAlike 3.0 Unported License.